Name: _____ Date: _____

BLM 1–7

Section 1.2 Extra Practice

1. Complete the table.

	Order of Rotation	Angle of Rotation	
		Degrees	Fraction of a Turn
a) 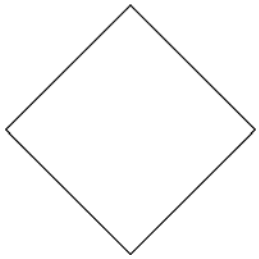			
b) 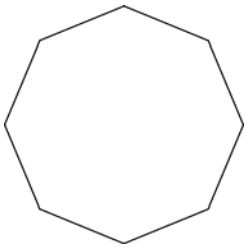			

2. Complete the table.

	Number of Lines of Symmetry	Order of Symmetry
a) 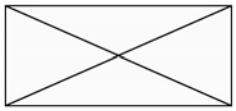		
b) 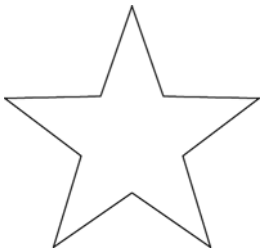		

3. Draw the lines of symmetry and show the centre of rotation for the shapes in #2.

Copyright © 2010, McGraw-Hill Ryerson
ISBN: 978–0–07–000219–7

Name: _____ Date: _____

4. Complete the table.

	Number of Lines of Symmetry	Angle of Rotation
a) 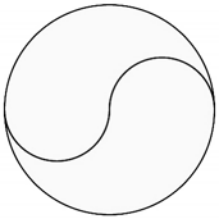		
b) 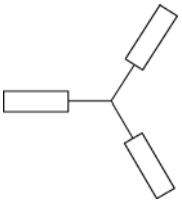		

5. a)

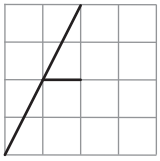

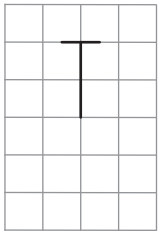

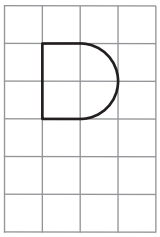

The following capital letters are only half drawn.

- Complete the letters.
- Draw the line(s) of reflection and/or the centre(s) of rotation.

b) Which letter can be completed using a reflection or a translation? _____
Give 1 reason for your answer.

_____

_____

Copyright © 2010, McGraw-Hill Ryerson
ISBN: 978–0–07–000219–7