Name: _____ Date: _____

# 4.1 Warm Up

**1.** Measure each shape.

**a)**

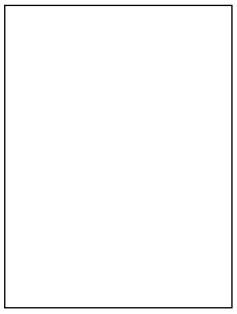

length: _____

width: _____

**b)**

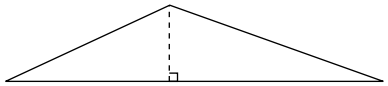

length of base: _____

height: _____

**2.** **a)** Use a ruler to draw a 2.5-cm line.
Draw a line that is twice as long.

2.5 × 2

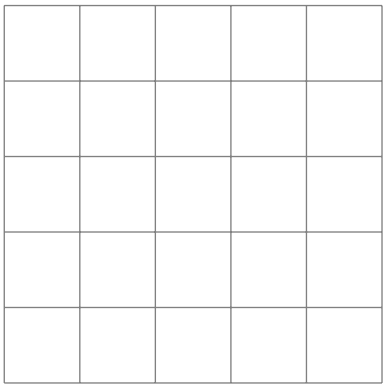

**b)**

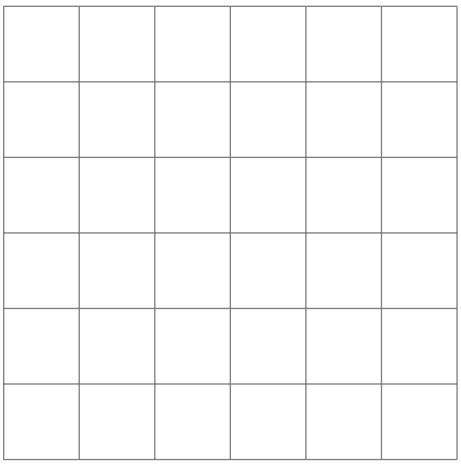

Use a ruler to draw a 6-cm line.
Draw a line that is $\frac{1}{3}$ as long.

6 ÷ 3

**3.** Multiply.

**a)** 3 × 4 = _____

**b)** 2 × 0.5 = _____

**c)** 4 × 0.25 = _____

**d)** 1.2 × 6 = _____

**4.** Complete.

**a)** double 5.1 = _____

**b)** 19 increased by 5 = _____

**c)** half of 48 = _____

**d)** 25 reduced by 7 = _____