Name: _____ Date: _____

BLM 3.7.1

# Investigate Table

Copy and complete this table. Use algebra tiles to help.

| Rectangle | Width | Length | Area | Equation<br>w × l = A |
|---|---|---|---|---|
| 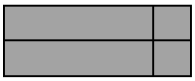 | 2 | $x + 1$ | $2x + 2$ | $2 \times (x + 1) = 2x + 2$ |
| 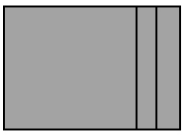 | $x$ | | $x^2 + 2x$ | |
| 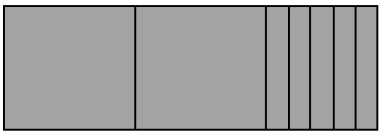 | | | | |
| 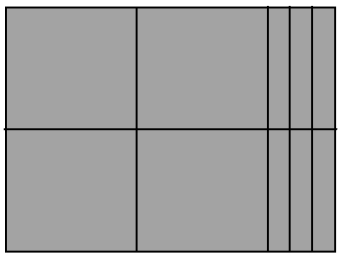 | $2x$ | $2x + 3$ | | |
| Create your own. | | | | |


Copyright © 2006 McGraw-Hill Ryerson Limited.