Name: _____ Date: _____

Practice: Get Ready

Classify Triangles

1. Classify each triangle according to its side lengths.

a)

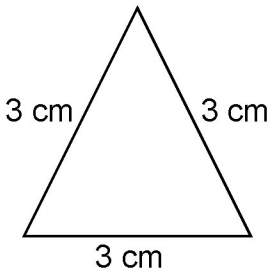

b)

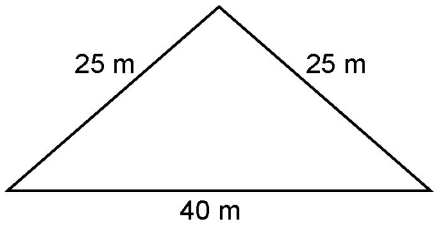

2. Classify each triangle according to its side lengths and angle measures.

a)

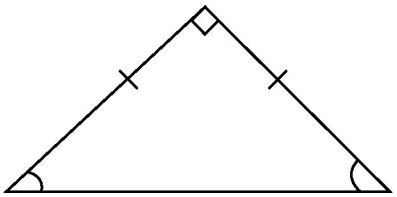

b)

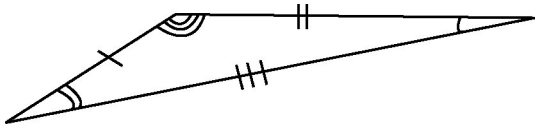

Classify Polygons

3. Is each quadrilateral regular or irregular? Name each quadrilateral.

a)

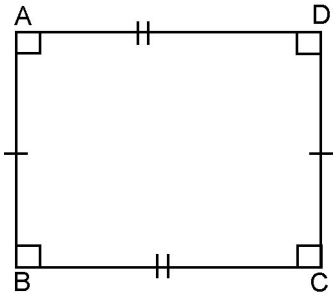

b)

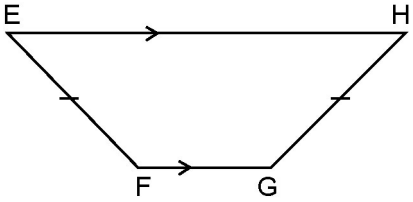

c)

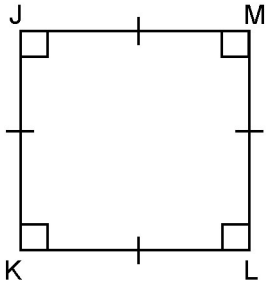

4. Is each polygon regular or irregular? Classify each polygon according to its number of sides.

a)

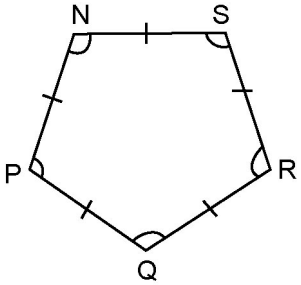

b)

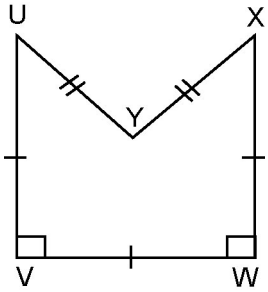

c)

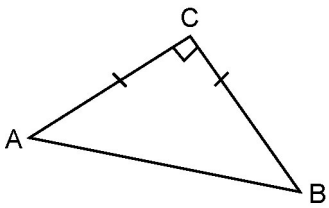

Copyright © 2006 McGraw-Hill Ryerson Limited.

Name: _____ Date: _____

Angle Properties

5. Find the measures of the indicated angles.

a)

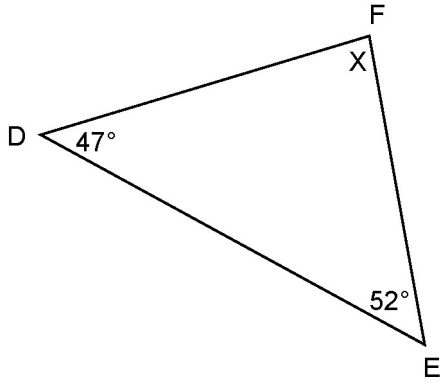

b)

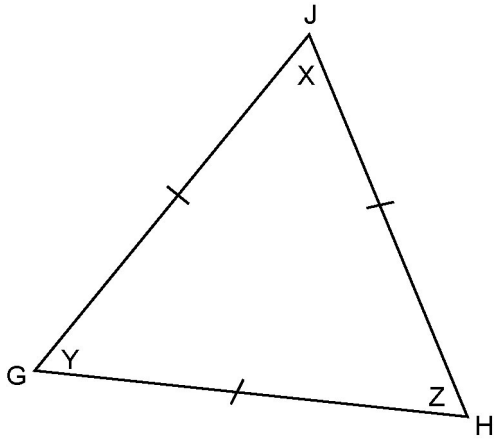

6. Find the measures of the indicated angles. Give reasons for your answers.

a)

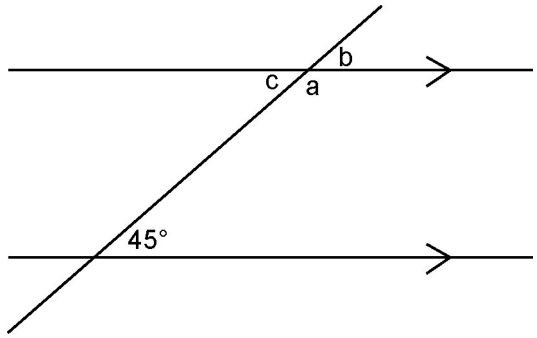

b)

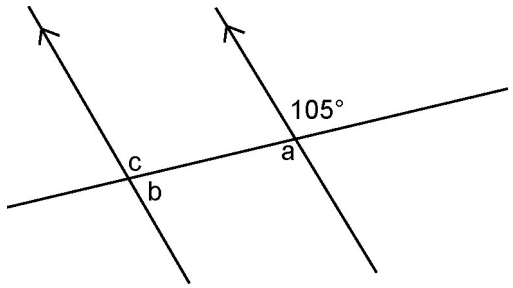

Copyright © 2006 McGraw-Hill Ryerson Limited.