Name: _____ Date: _____

BLM 12–16

Section 12.4 Extra Practice

1. Which shapes can be used to create an Escher-style tessellation? Justify your choices.

a)

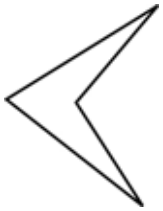

b)

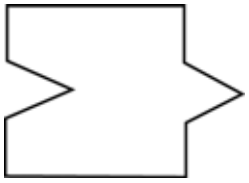

c)

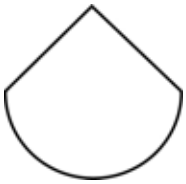

2. For each tessellation below,

- tell what polygon was used to create the tessellation
- tell which transformation was used to create the tessellation

a)

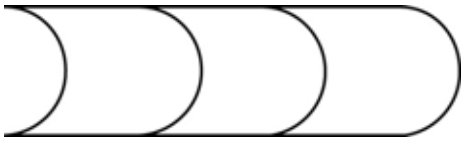

b)

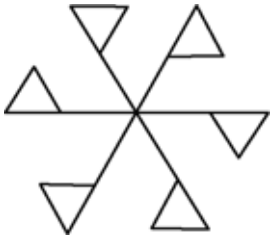

c)

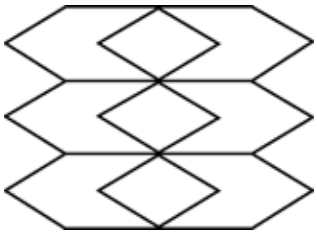

3. Research facts about M.C. Escher. For example:

- Where was he born?
- In which country did he live while he was creating his art?
- Is he still alive?

Write a paragraph about Escher and his work.

Copyright © McGraw-Hill Ryerson, 2008