Name: _____ Date: _____

BLM 5–6

Section 5.1 Extra Practice

1. Label the diagram.

a) _____

b) _____

c) _____

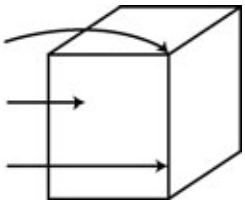

2. Draw the front, side, and top views of the cube from #1 and label each view.

3. Rotate the following objects 90° clockwise, then draw them on the grid paper.

a)

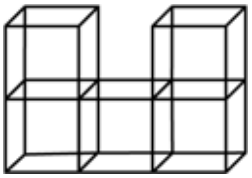

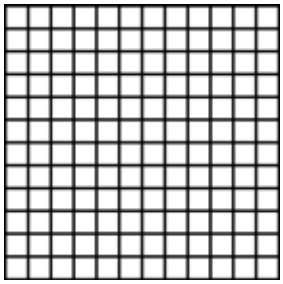

b)

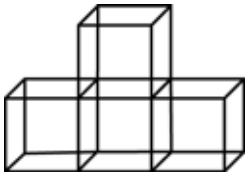

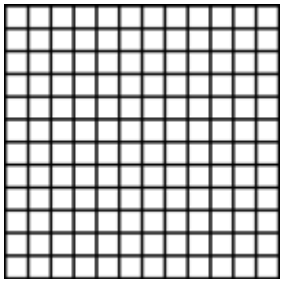

4.

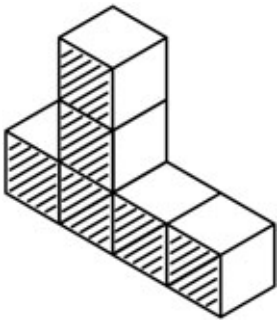

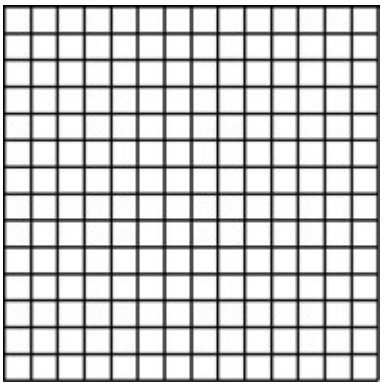

Draw the front, side, and top views of the solid on the grid paper.

Copyright © McGraw-Hill Ryerson, 2008