Name: _____ Date: _____

BLM 5–10

Section 5.2 Math Link

This worksheet will help you with the Math Link on page 175.

1. a)

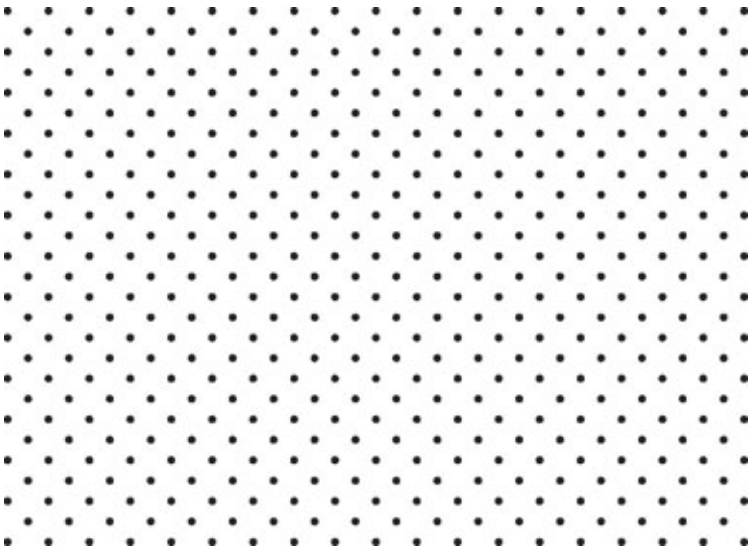

Create a 3-D sketch of a prism-shaped building for your miniature community.

Name of building _____

Shape of building _____

b)

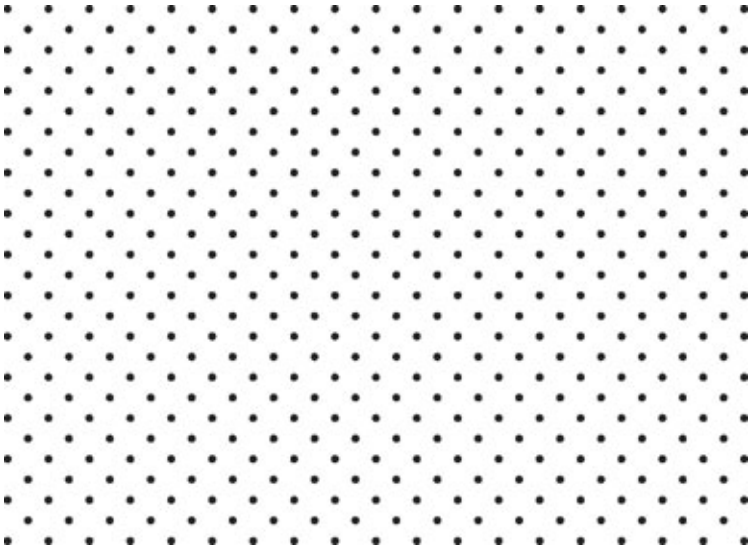

Draw a net of the building. Label all measurements on the net.

Copyright © McGraw-Hill Ryerson, 2008

Name: _____ Date: _____

BLM 5–10
(continued)

2. a) Create a 3-D sketch of a cylinder-shaped building for your miniature community.

Name of building _____

Shape of building _____

b) Draw a net of the building. Label all measurements on the net.

Copyright © McGraw-Hill Ryerson, 2008