Name: _____ Date: _____

BLM 7–7

Section 7.2 Extra Practice

1. Determine the volume of each cube.

a)

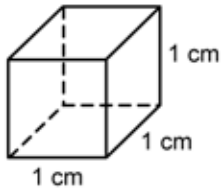

b)

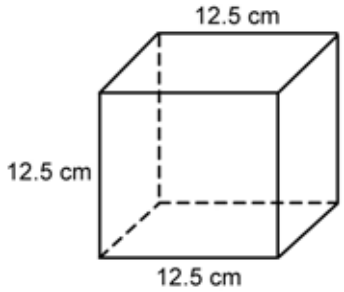

c)

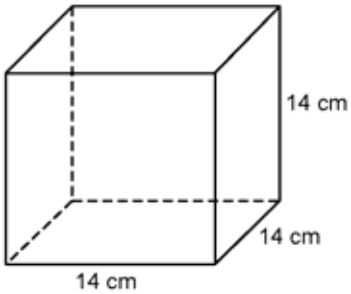

2. What is the volume of each right triangular prism?

a)

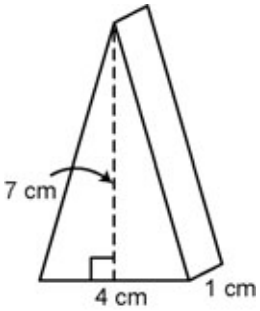

b)

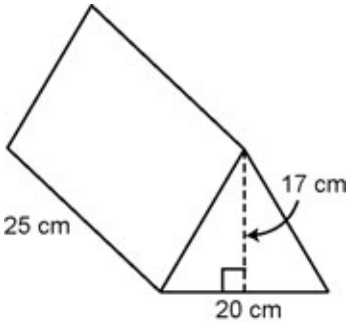

c)

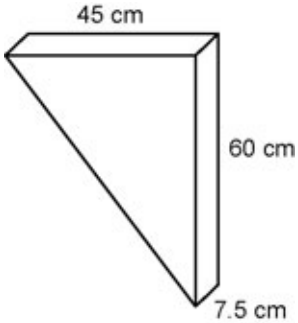

3. Determine the volume of the contents of each right prism.

a)

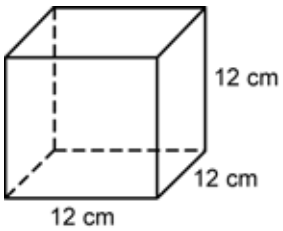

$\frac{3}{4}$ full

b)

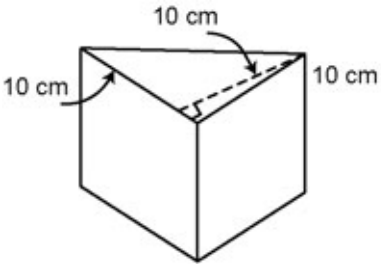

$\frac{1}{2}$ full

c)

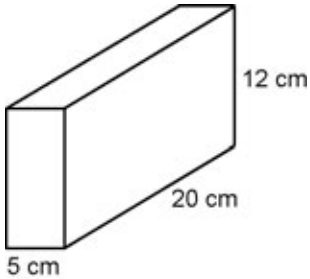

$\frac{2}{5}$ full

4. What is the area of the base of each right triangular prism?

a) volume = 90 cm^3, height = 10 cm

b) volume = 864 cm^3, height = 6 cm

c) volume = 1 cm^3, height = 1 cm

Copyright © McGraw-Hill Ryerson, 2008