Name: _____ Date: _____

BLM 3–2

Geometry and Measurement

1. Predict which angle has a measure of about 75°. Check your prediction by measuring the angle.

a)

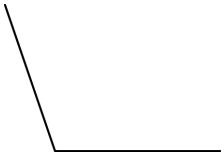

b)

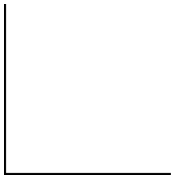

c)

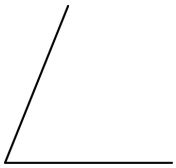

d)

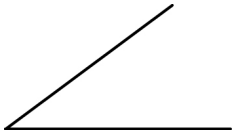

2. In each diagram, all angles are right angles. Find the missing lengths for P and Q.

a)

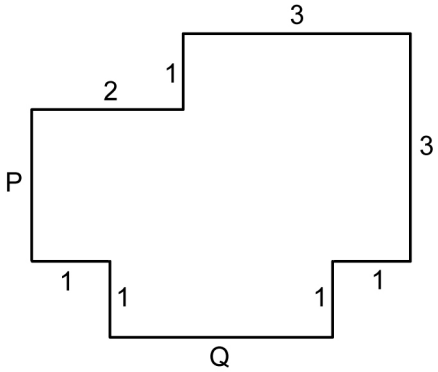

b)

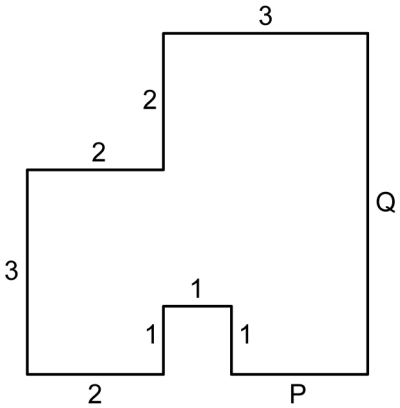

3. Find the area for each shape by counting all the unit squares and half squares.

a)

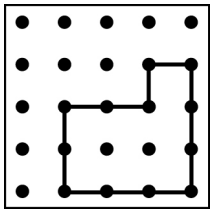

b)

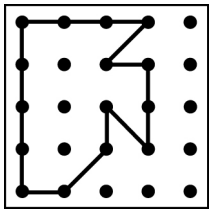

c)

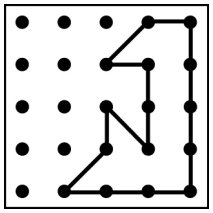

4. Measure to find the area of the following shapes. Give your answers in square centimetres.

a)

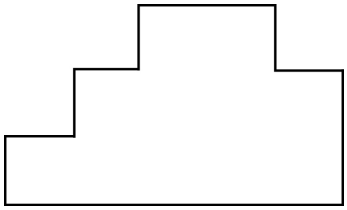

b)

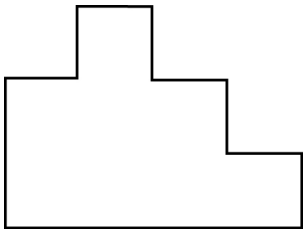

Copyright © McGraw-Hill Ryerson, 2006