Name: _____ Date: _____

BLM 3–7

Section 3.3 Extra Practice

1. Fill in the blanks to complete these sentences. The first letter of each missing word has been provided.

An a_____ b_____ divides an angle into two e_____ parts.
An angle that is less than 90° is called an a_____ angle.
An angle that is 90° is called a r_____ angle.
An angle that is greater than 90° and less than 180° is called an o_____ angle.

2. In each blank, write whether the angle is an acute, obtuse, or right angle.

a)

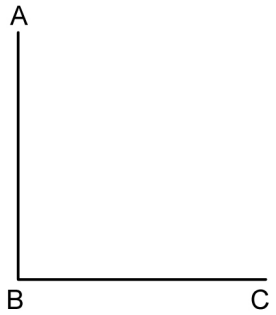

_____

b)

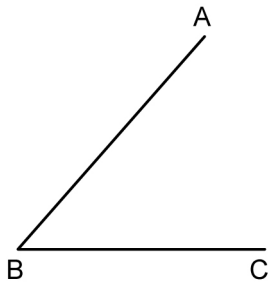

_____

c)

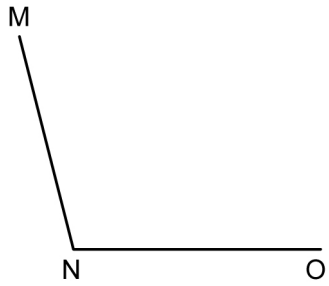

_____

3. Measure each angle. Write the measure in the blank. Then use a protractor, ruler, and pencil to bisect the angles.

a)

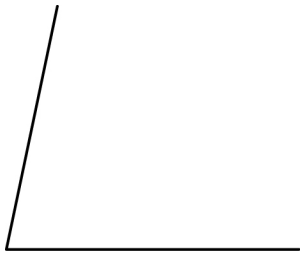

_____

b)

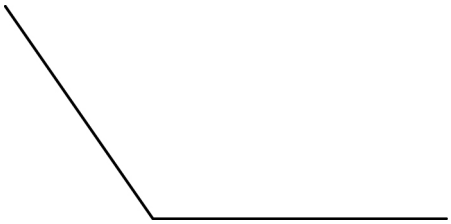

_____

Copyright © McGraw-Hill Ryerson, 2006