Name: _____ Date: _____

BLM 8–1

Chapter 8 Self-Assessment

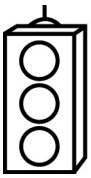

RED — I have not started moving in this area.
YELLOW — I am moving along with caution in this area.
GREEN — I am moving along confidently in this area.

BEFORE	DURING (What I can do if I mark yellow or red.)	AFTER (Proof that I can do this.)
8.1		
I can draw a circle with a given radius.		
I can draw a circle with a given diameter.		
I can determine the diameter of a circle given its radius.		
I can determine the radius of a circle given its diameter.		
8.2		
I can estimate and calculate the circumference of a circle given its diameter or its radius.		
I can solve problems involving the circumference of circles.		

Copyright © McGraw-Hill Ryerson, 2006

Name: _____ Date: _____

BLM 8–1
(continued)

8.3		
I can explain how to determine the area of a circle.		
I can estimate and calculate the area of a circle.		
I can solve problems involving the area of a circle.		
8.4		
I can read circle graphs.		
I can use circle graphs to solve problems.		
8.5		
I can construct a circle graph with technology.		
I can construct a circle graph without technology.		

Copyright © McGraw-Hill Ryerson, 2006