Name: _____ Date: _____

BLM 9–4

Section 9.2 Extra Practice

1. What addition statement does each diagram represent?
Example: (+4) + (+3) = +7

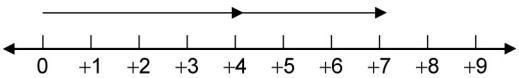

a)

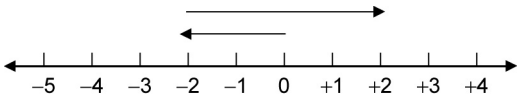

b)

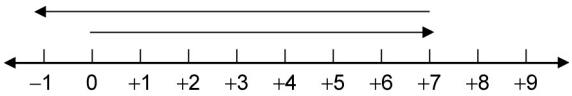

c)

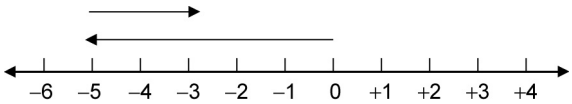

2.

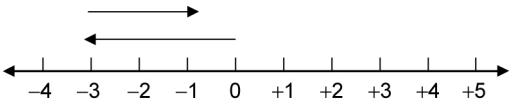

Add using a number line. Complete the addition statement.
Example: (–3) + (+2) = –1

a)

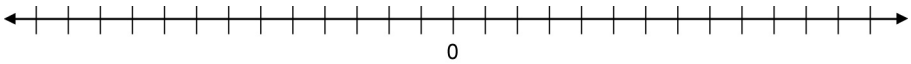

(–5) + (+6) = _____

b)

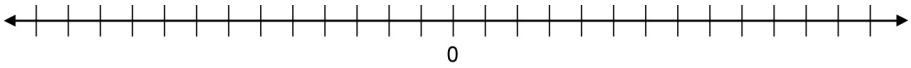

(–3) + (–2) = _____

c)

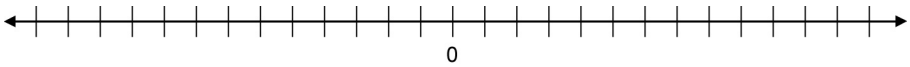

(+8) + (–10) = _____

3.

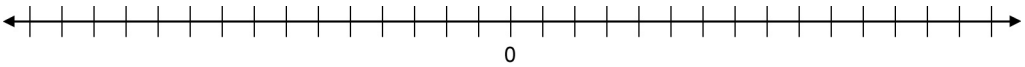

Pam's mom gave her $15. Pam spent $9 at the store. How much money does she have left? Use a number line to help determine your answer.

Copyright © McGraw-Hill Ryerson, 2006