Name: _____ Date: _____

BLM 9–5

Section 9.2 Math Link

This worksheet will help you with the Math Link on page 322.

A hockey player's plus/minus (+/–) score in a game is calculated as follows.

- The player scores +1 if he or she is on the ice when the player's team scores an even-strength or short-handed goal.
- The player scores –1 if he or she is on the ice when the opposing team scores an even-strength or short-handed goal.
- Power-play goals and penalty shots are not counted.

Canadian Sidney Crosby began playing professionally in the NHL at the age of 18. The table shows Sidney's plus/minus scores in some early games in his NHL rookie season with the Pittsburgh Penguins.

Opposing Team	Sidney's +/– Score
Boston Bruins	0
New Jersey Devils	–1
Carolina Hurricanes	–1
Boston Bruins	+2
New Jersey Devils	–2
Boston Bruins	+1
Carolina Hurricanes	–1
New Jersey Devils	–2

What was Sidney's total plus/minus score in the following games?
Write an addition statement for each one. Show your addition on the number line.

a)

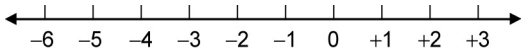

the two games against the Carolina Hurricanes

b)

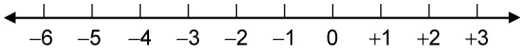

the three games against the Boston Bruins

c)

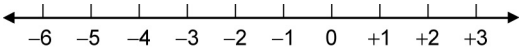

the three games against the New Jersey Devils

d)

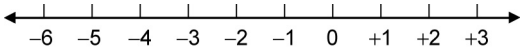

all the games shown in the table

Copyright © McGraw-Hill Ryerson, 2006